Hoe laat is het?

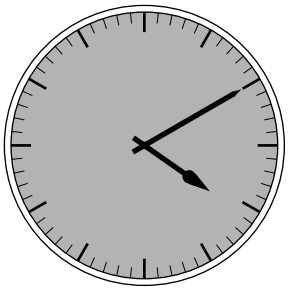

. . .

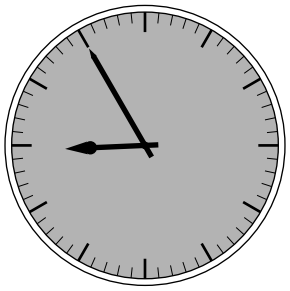

. . .

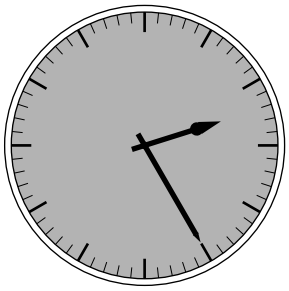

. . .

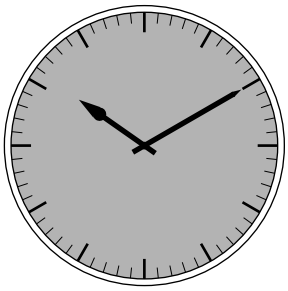

. . .

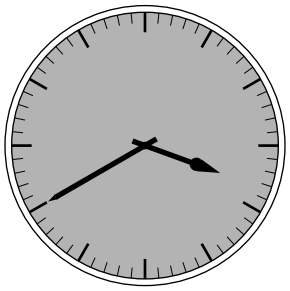

. . .

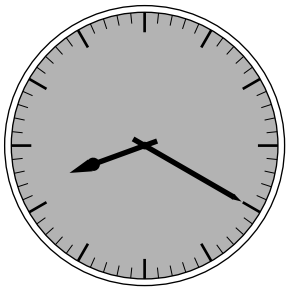

. . .

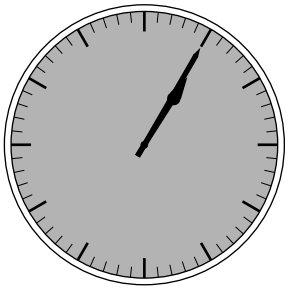

. . .

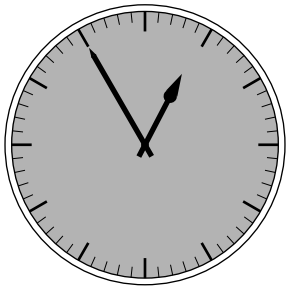

. . .

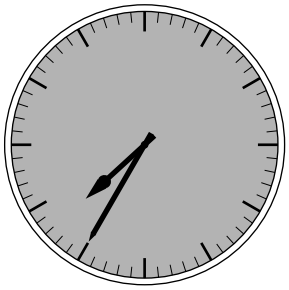

. . .

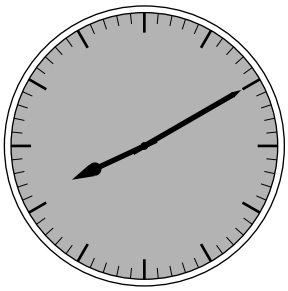

. . .

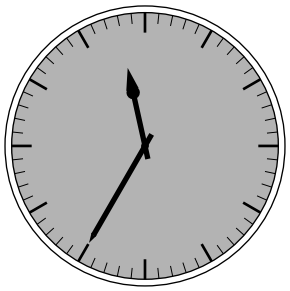

. . .

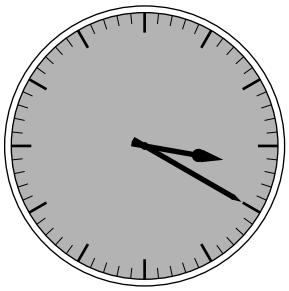

. . .

Onderwerp: klokkijken
Bestemd voor: groep 4 en hoger

Antwoorden:

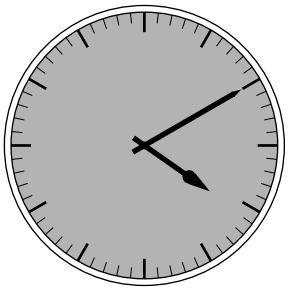

10 over 4

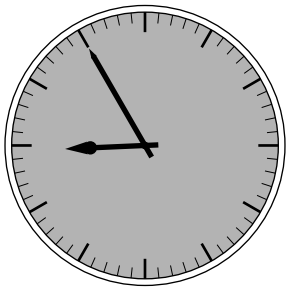

5 voor 9

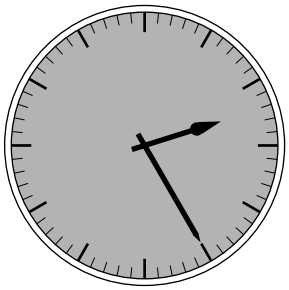

5 voor half 3

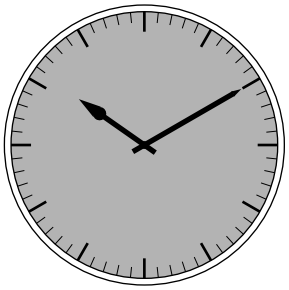

10 over 10

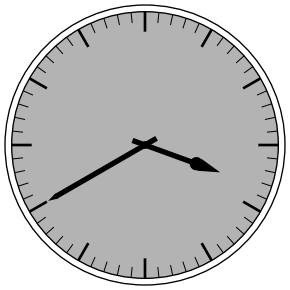

10 over half 4

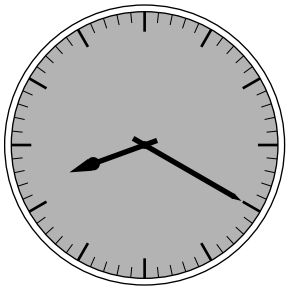

10 voor half 9

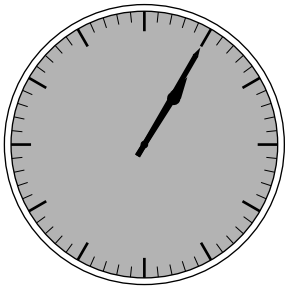

5 over 1

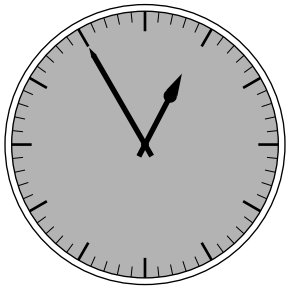

5 voor 1

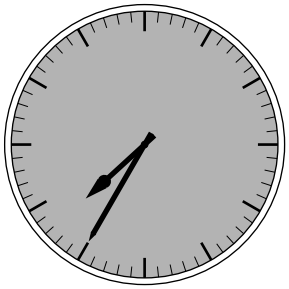

5 over half 8

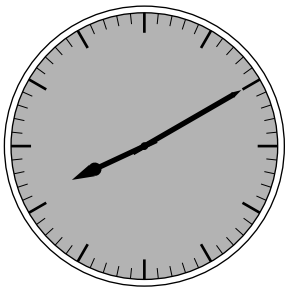

10 over 8

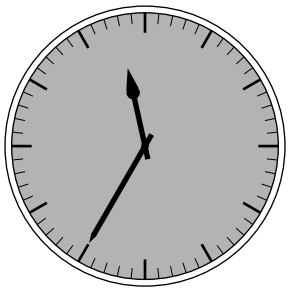

5 over half 12

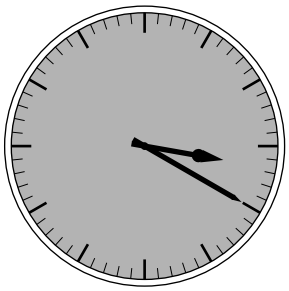

10 voor half 4