Hoe laat is het?

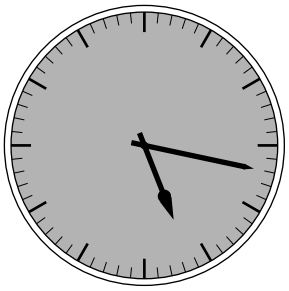

. . .

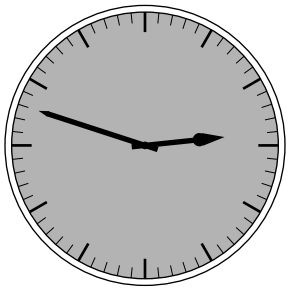

. . .

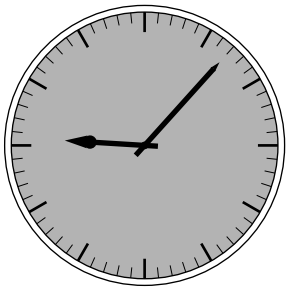

. . .

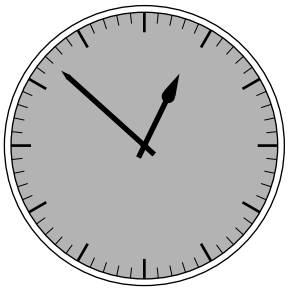

. . .

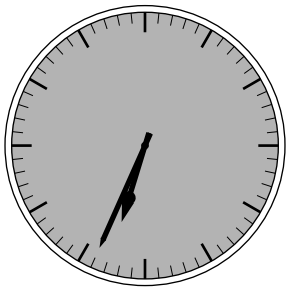

. . .

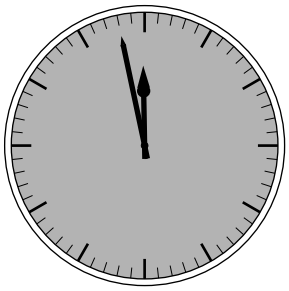

. . .

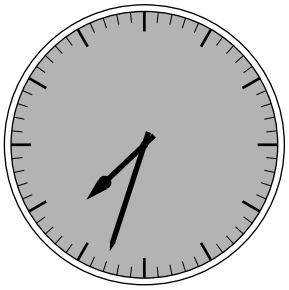

. . .

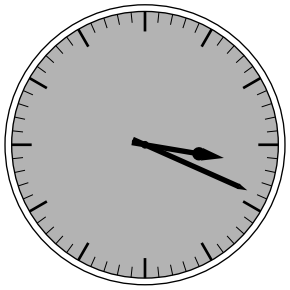

. . .

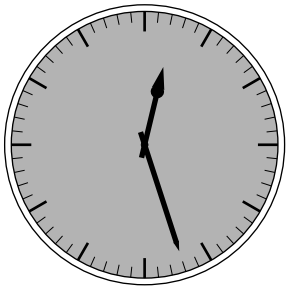

. . .

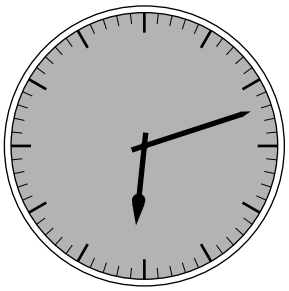

. . .

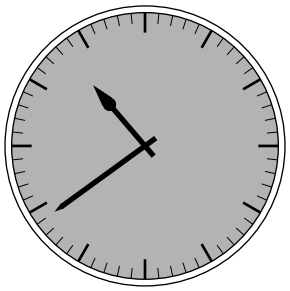

. . .

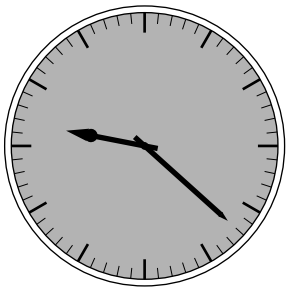

. . .

Onderwerp: klokkijken
Bestemd voor: groep 4 en hoger

Antwoorden:

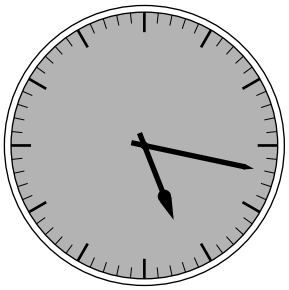

13 minuten voor half 6

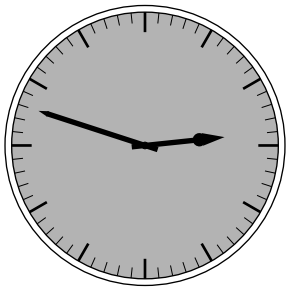

12 minuten voor 3

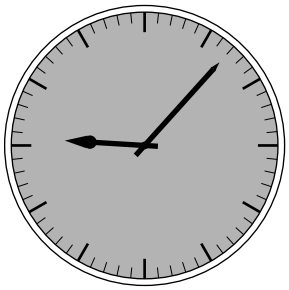

7 minuten over 9

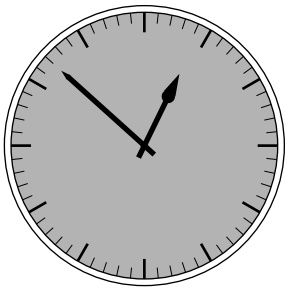

8 minuten voor 1

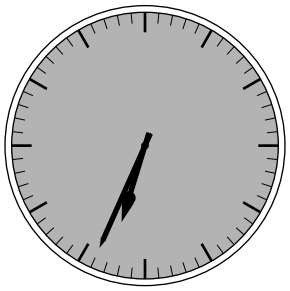

4 minuten over half 7

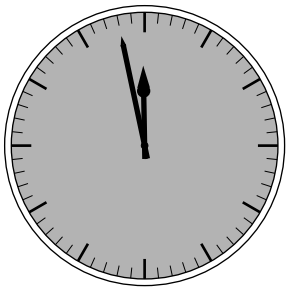

2 minuten voor 12

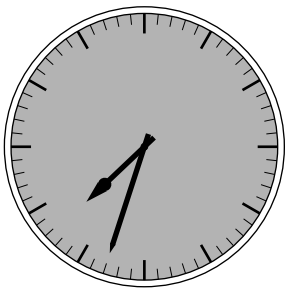

3 minuten over half 8

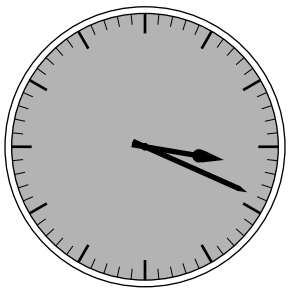

11 minuten voor half 4

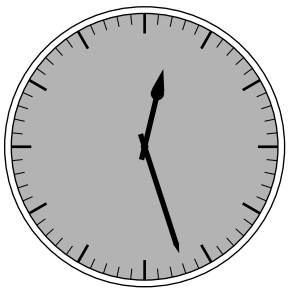

3 minuten voor half 1

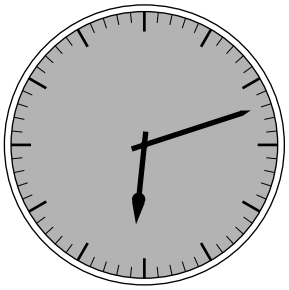

12 minuten over 6

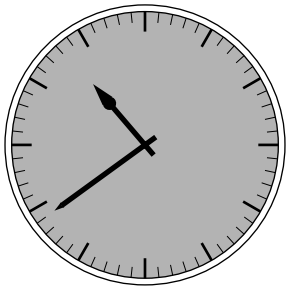

9 minuten over half 11

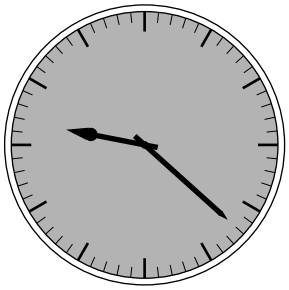

8 minuten voor half 10