Hoe laat is het over drie kwartier?

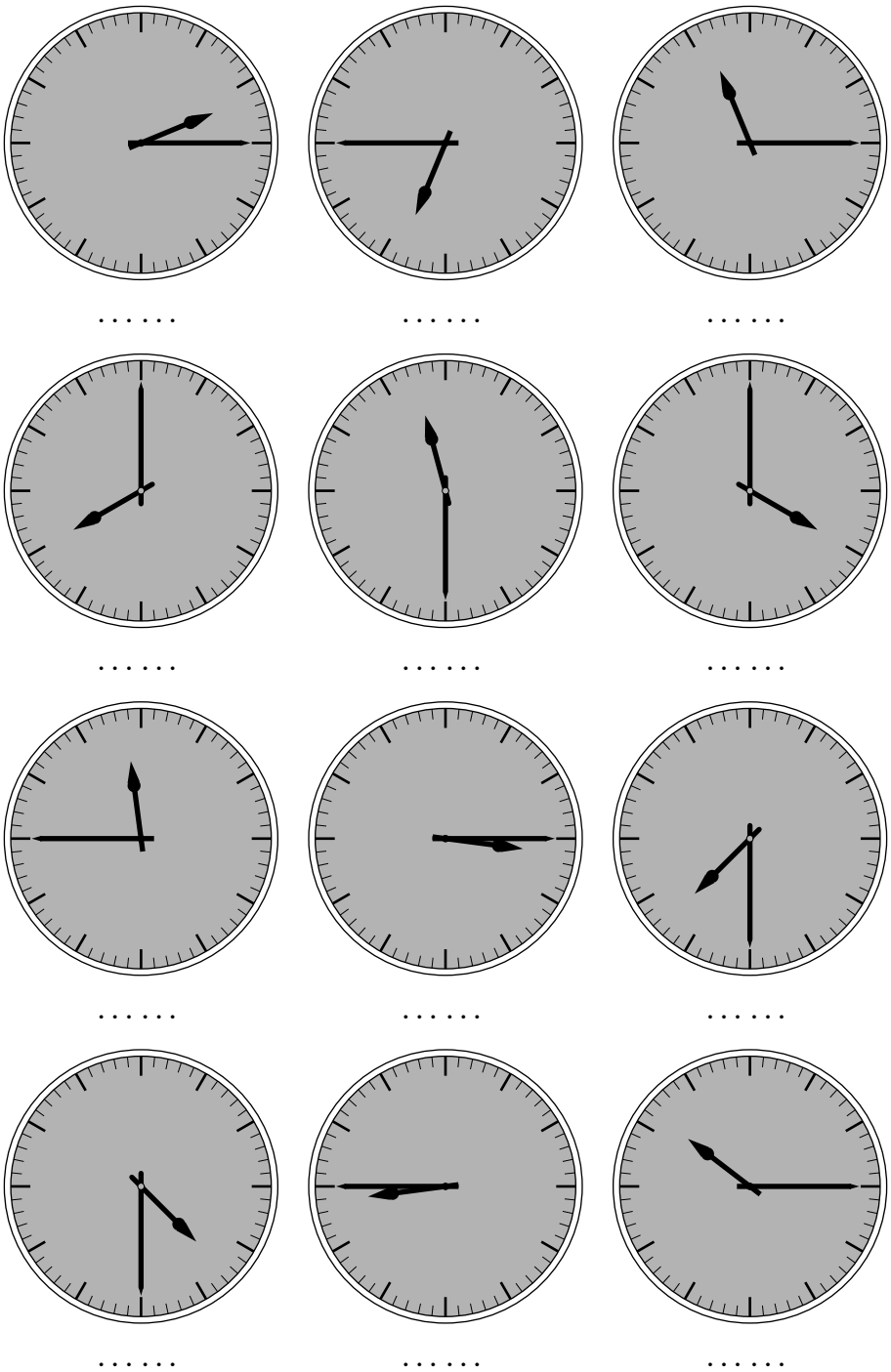

Onderwerp: klokkijken
Bestemd voor: groep 4 en hoger

Antwoorden: over drie kwartier is het . . .

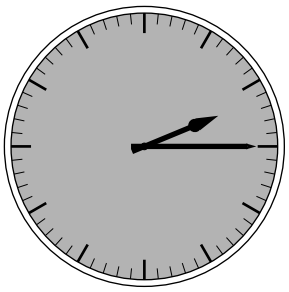

. . . 3 uur

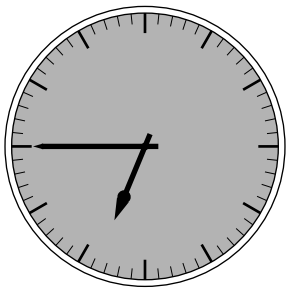

. . . half 8

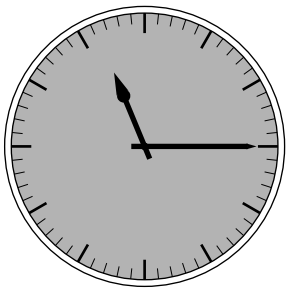

. . . 12 uur

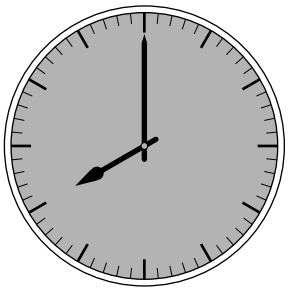

. . . kwart voor 9

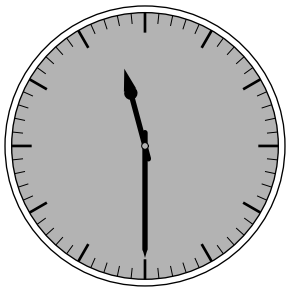

. . . kwart over 12

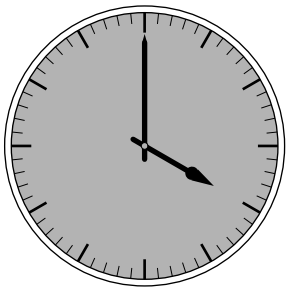

. . . kwart voor 5

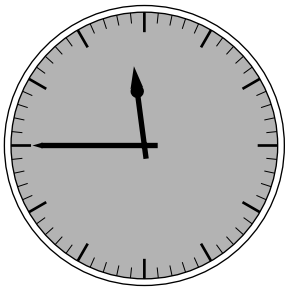

. . . half 1

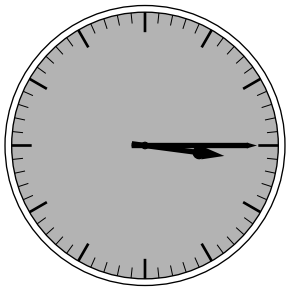

. . . 4 uur

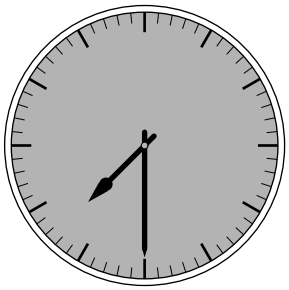

. . . kwart over 8

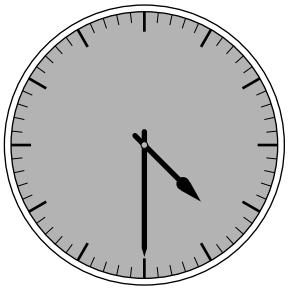

. . . kwart over 5

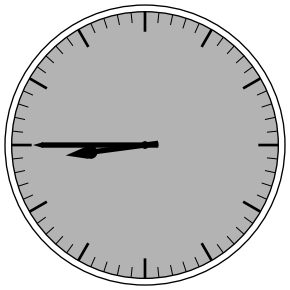

. . . half 10

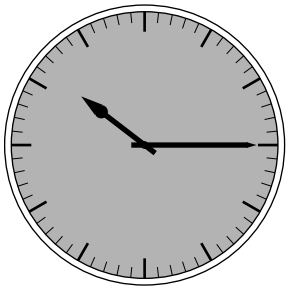

. . . 11 uur

Onderwerp: klokkijken
Bestemd voor: groep 4 en hoger