Hoe laat was het drie kwartier geleden?

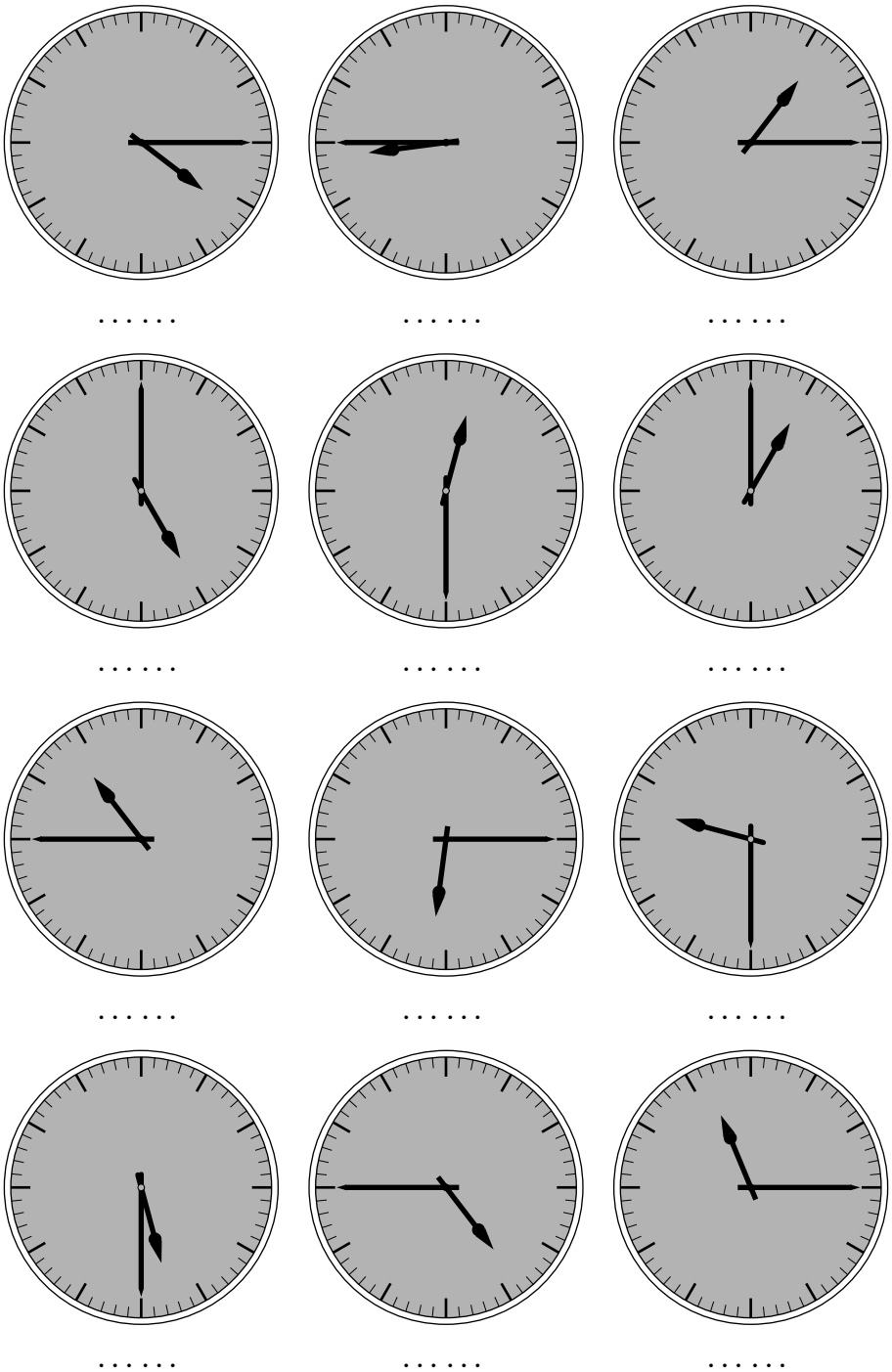

Onderwerp: klokkijken
Bestemd voor: groep 4 en hoger

Antwoorden: drie kwartier geleden was het . . .

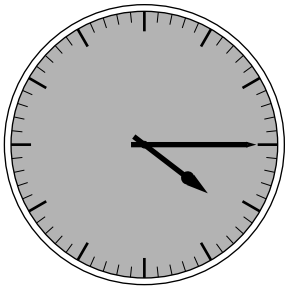

. . . half 4

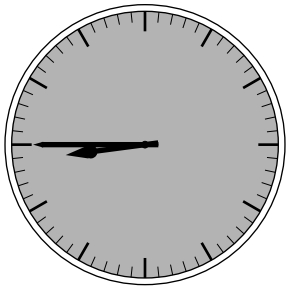

. . . 8 uur

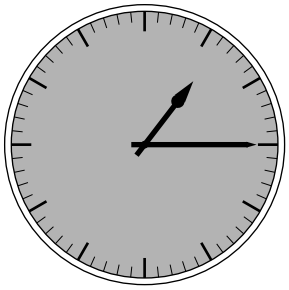

. . . half 1

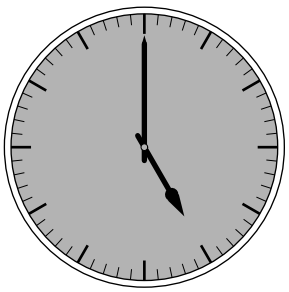

. . . kwart over 4

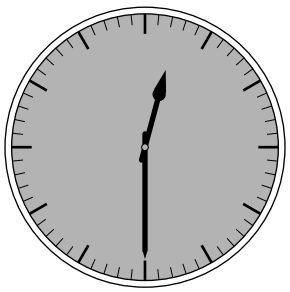

. . . kwart voor 12

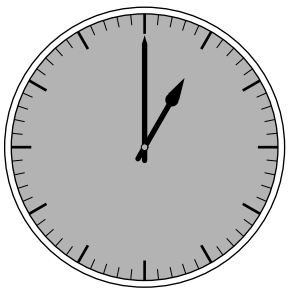

. . . kwart over 12

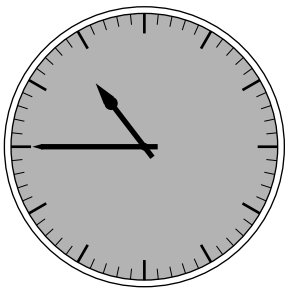

. . . 10 uur

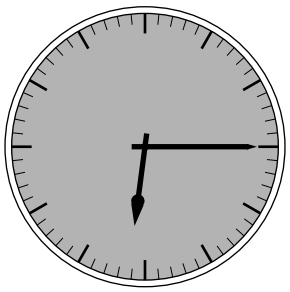

. . . half 6

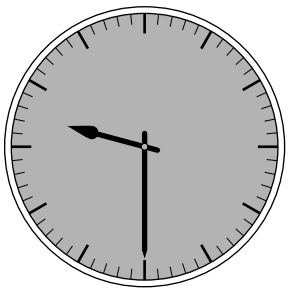

. . . kwart voor 9

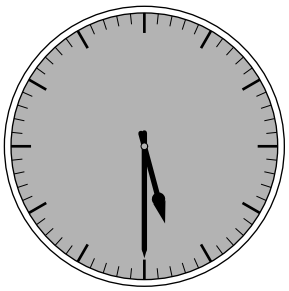

. . . kwart voor 5

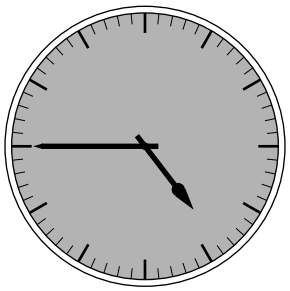

. . . 4 uur

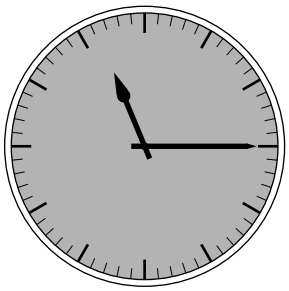

. . . half 11

Onderwerp: klokkijken
Bestemd voor: groep 4 en hoger