Hoe laat is het?

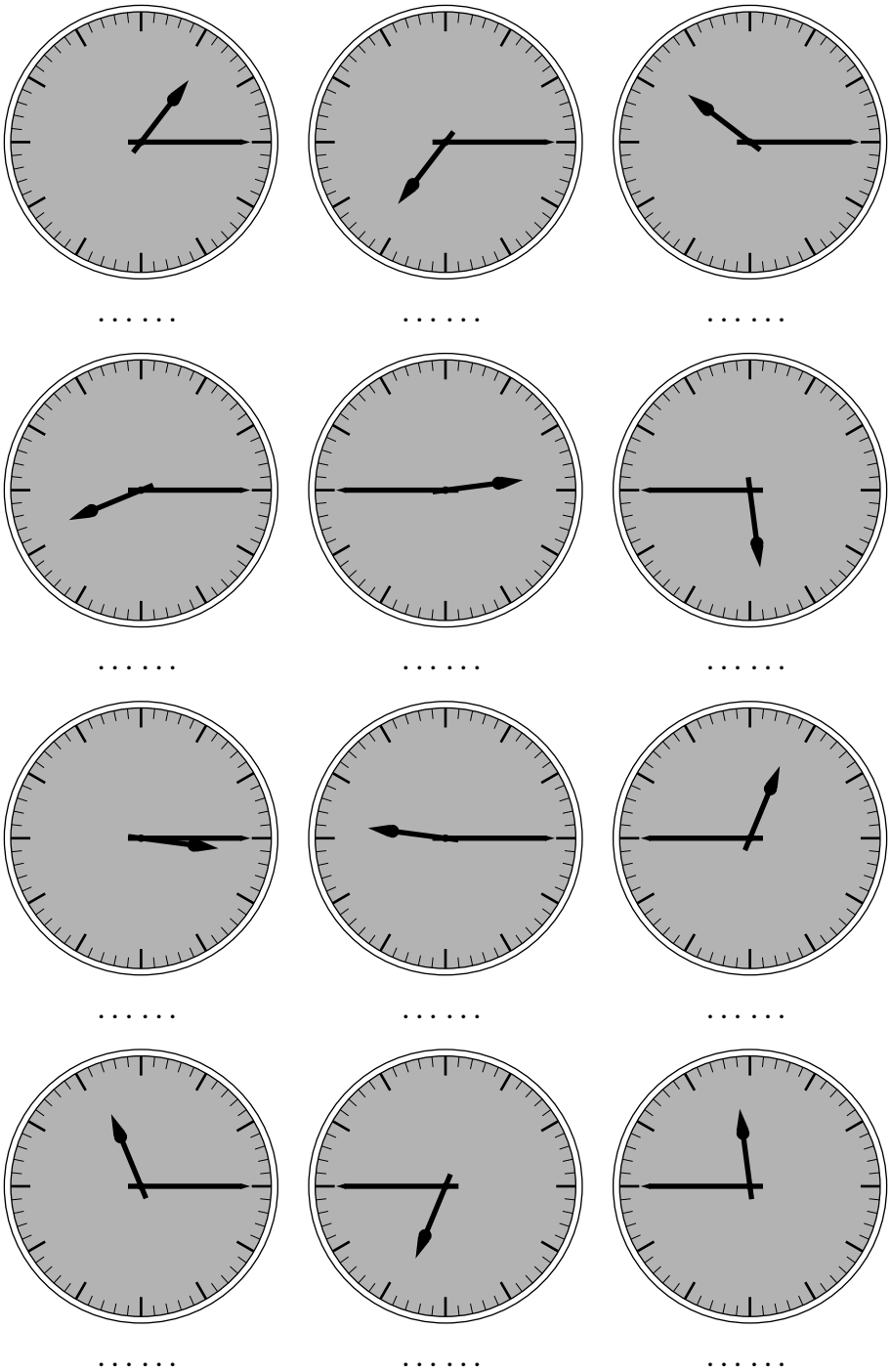

Onderwerp: klokkijken
Bestemd voor: groep 4 en hoger

Hoe laat is het? Antwoorden:

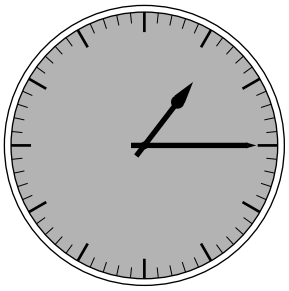

kwart over 1

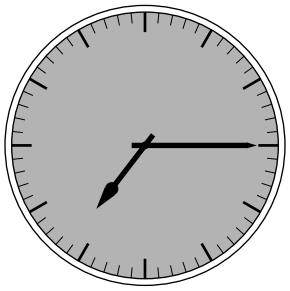

kwart over 7

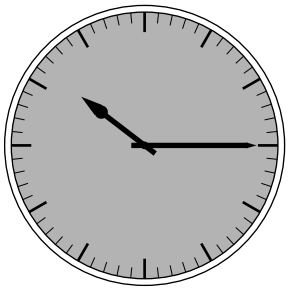

kwart over 10

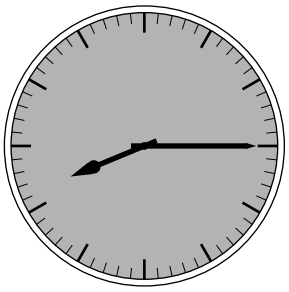

kwart over 8

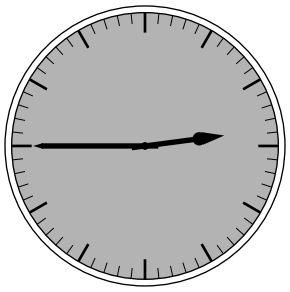

kwart voor 3

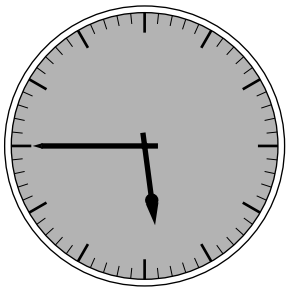

kwart voor 6

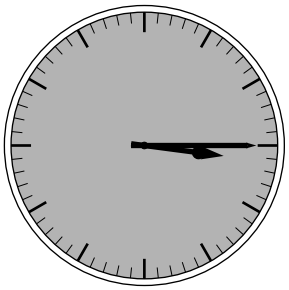

kwart over 3

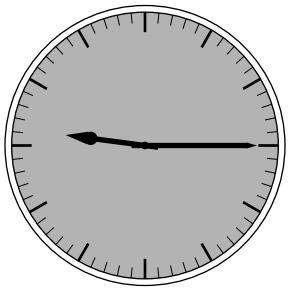

kwart over 9

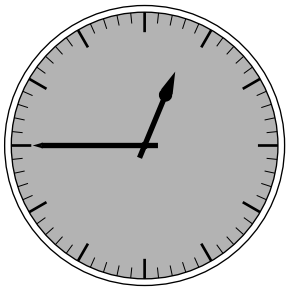

kwart voor 1

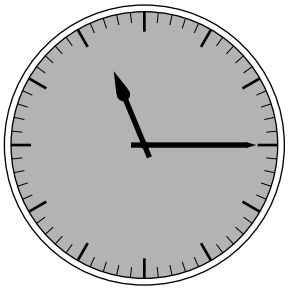

kwart over 11

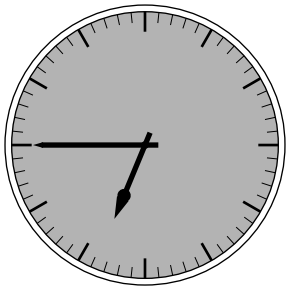

kwart voor 7

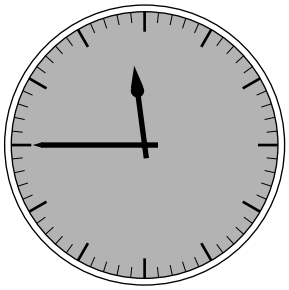

kwart voor 12